‘Improve your IQ’ Newsletter Quiz April 2012

1.

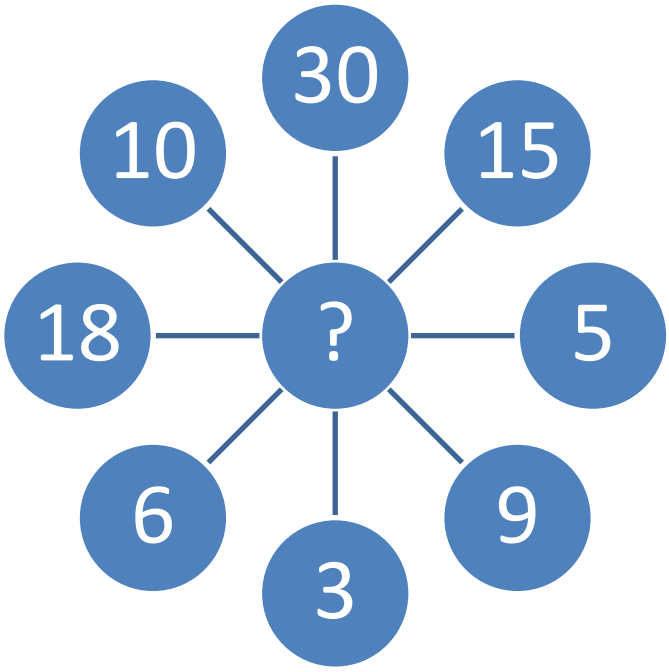

Can you replace the question mark?

2. Which of the five numbered pieces goes in the shaded area?

A	C	F	J	O	U	B	J	S	C
B	E	I	N	T	A	I	R	B	L
D	H	M	S	Z	H	Q	A	K	T
G	J	R	Y			Z	J	S	A
K	Q	X					R	Z	G
P	W	E					Y	F	L
V	D	M	W			X	E	K	P
C	L	V	F	O	W	D	J	O	S
K	U	E	N	V	C	I	N	R	U
T	D	M	U	B	H	M	Q	T	V

1

	G	P	
Q	H	X	N
F	O	Y	I
	G	P	

2

	F	N	
G	X	O	G
P	H	Y	P
	Q	I	

3

	E	K	
D	J	O	S
I	N	R	U
	Q	T	

4

	G	P	
F	O	Y	I
N	X	H	Q
	G	P	

5

	G	M	
F	L	R	Y
K	Q	X	F
	W	E	

Answers:
Q1: 90. The centre number is the total when you multiply each connecting line.
Q2: 4. The main grid has got all the letters of the alphabet running diagonally from left to right through it, starting in the top left-hand corner, and continuing throughout.

3.

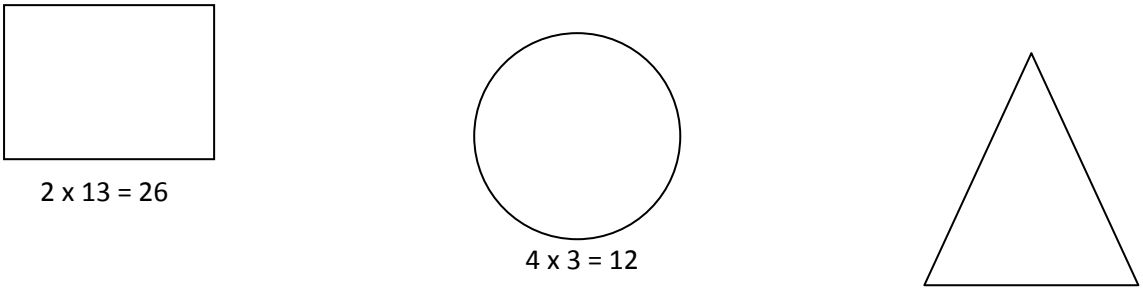

A man was in a burger bar one day. When he had finished his meal he drew the following picture in green ink on his bill**:**

As he handed the bill to the waitress with his money she said to him "you're in the Navy aren't you?" How did she know?

4. **Which number finishes the sequence?**

2	**4**	**7**	**11**	**16**	**?**

5. **Can you fill in the blanks?**

B	**J**
E	**N**
?	**?**
K	**V**
N	**Z**
Q	**D**

Answers:
Q3: He was in uniform.
Q4: 22. The difference between each number increases by an extra one each step. .
Q5: H & R. The first Square increases by three letters each step and the second by four.